WHAT TIME IS IT?

Read the times.Draw the hour and minute hands of the clocks below

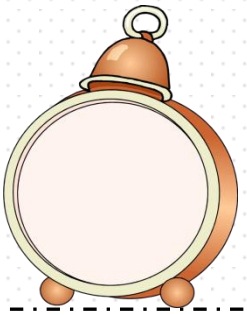

It's five o'clock

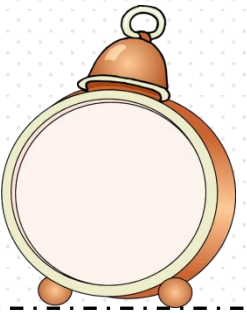

It's seven o'clock

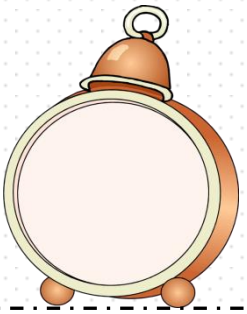

It's twelve o'clock

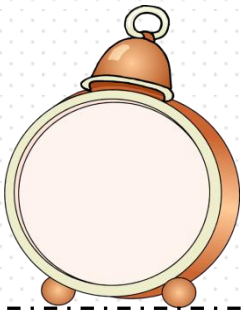

It's three o'clock

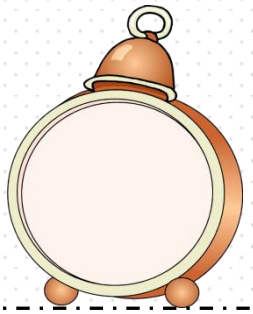

It's eight o'clock

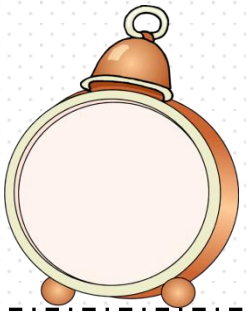

It's half past one

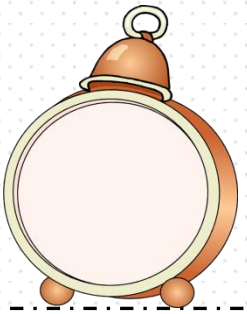

It's half past nine

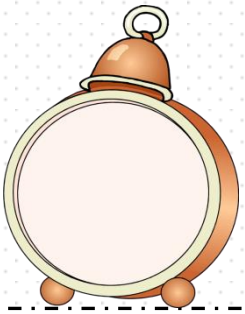

It's half past six

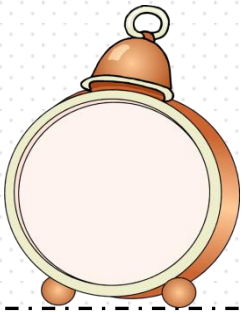

It's half past two

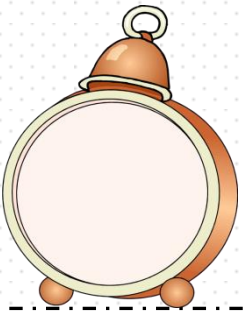

It's half past four

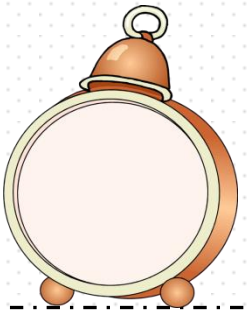

It's quarter past ten

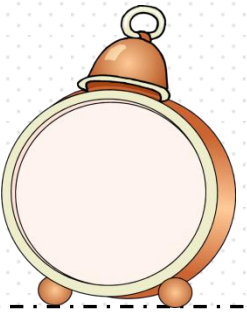

It's quarter past one

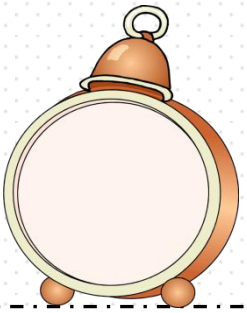

It's quarter past five

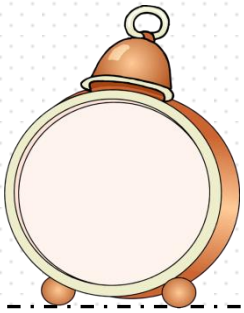

It's quarter past nine

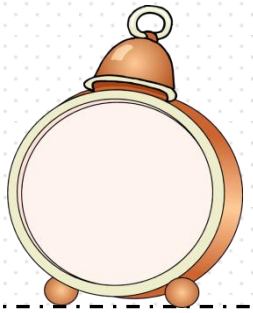

It's quarter past six

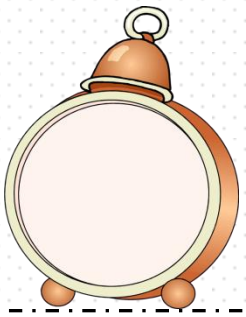

It's quarter to seven

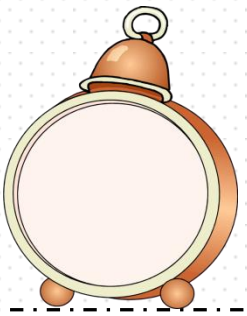

It's quarter to three

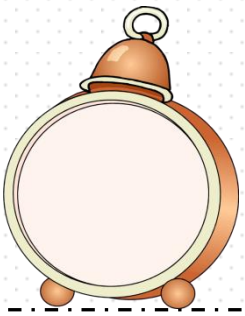

It's quarter to eight

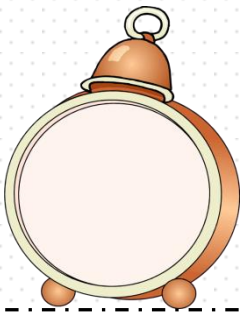

It's quarter to four

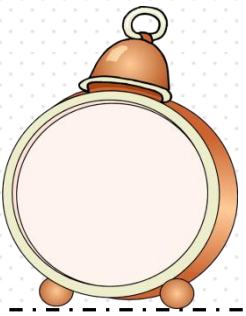

It's quarter to three

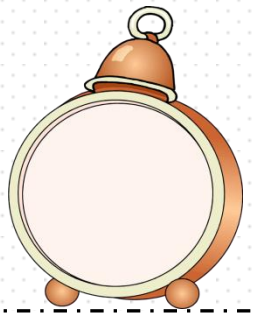

It's half past seven

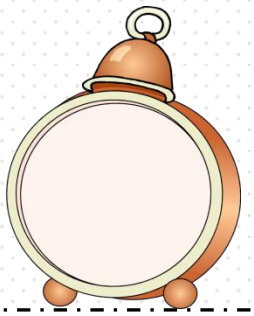

It's quarter to one

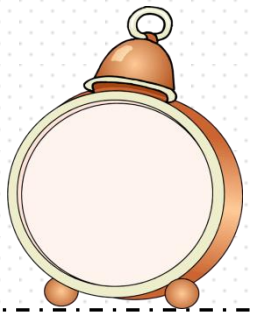

It's quarter past two

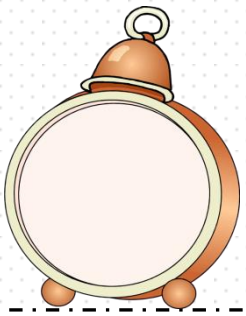

It's eleven o'clock

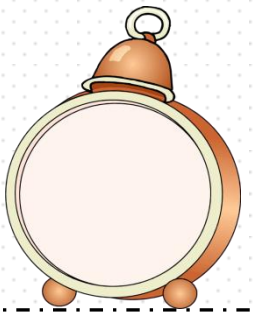

It's half past three

Copyright © 2013. englishwsheets.com. All rights reserved.

WHAT TIME IS IT?

Read the times.Draw the hour and minute hands of the clocks below

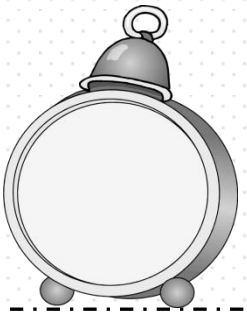

It's five o'clock

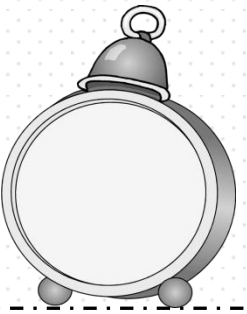

It's seven o'clock

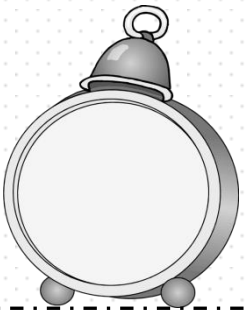

It's twelve o'clock

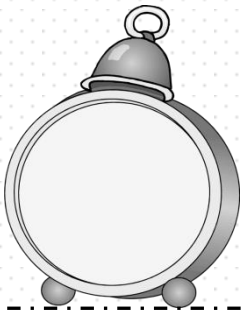

It's three o'clock

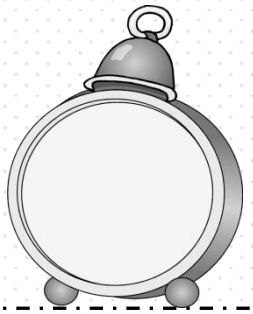

It's eight o'clock

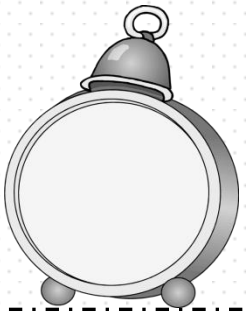

It's half past one

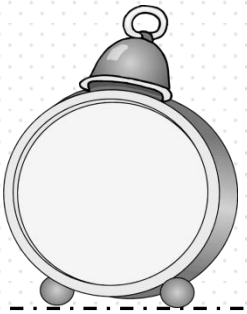

It's half past nine

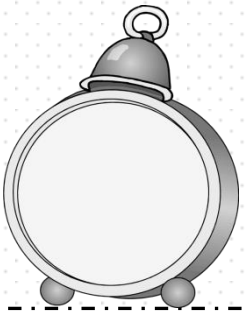

It's half past six

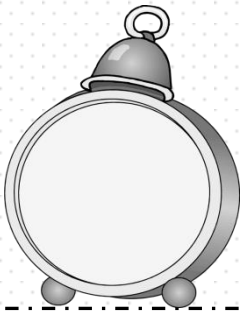

It's half past two

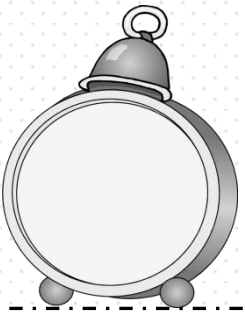

It's half past four

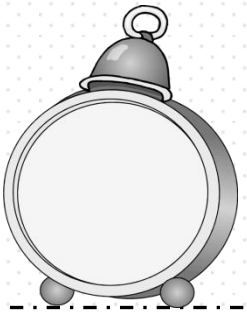

It's quarter past ten

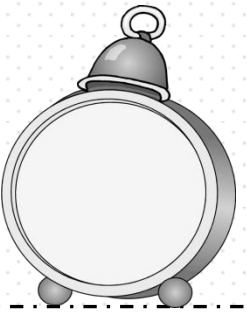

It's quarter past one

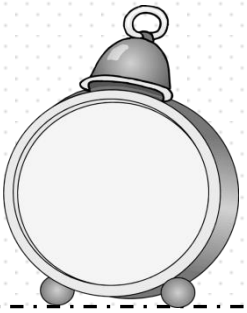

It's quarter past five

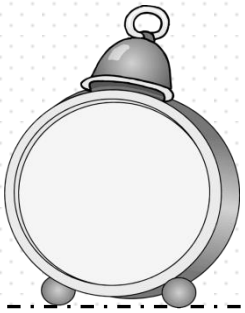

It's quarter past nine

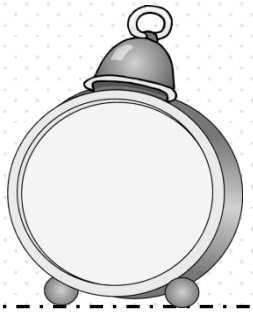

It's quarter past six

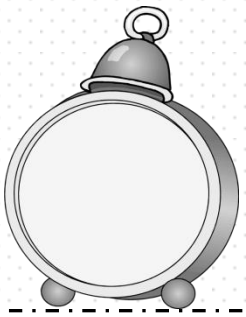

It's quarter to seven

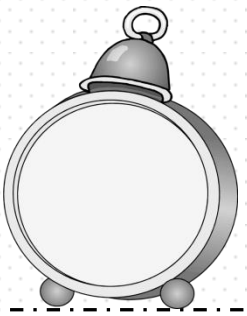

It's quarter to three

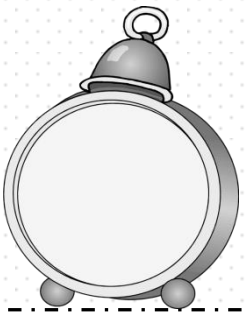

It's quarter to eight

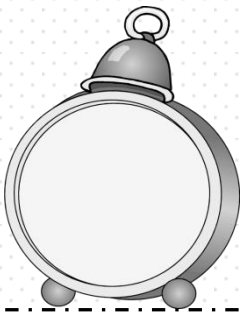

It's quarter to four

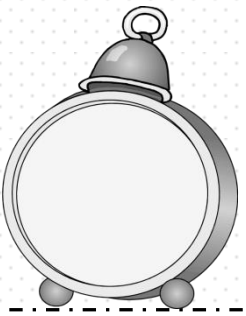

It's quarter to three

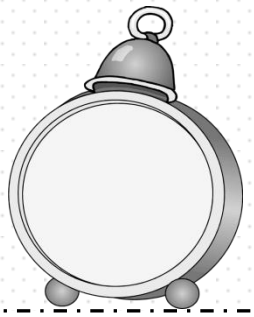

It's half past seven

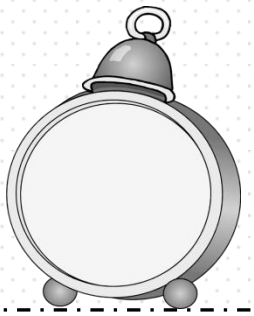

It's quarter to one

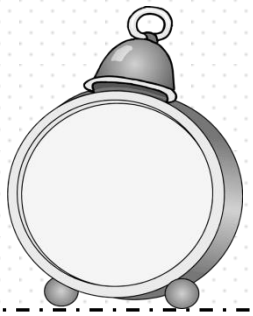

It's quarter past two

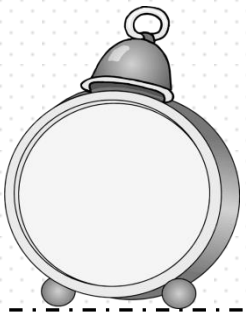

It's eleven o'clock

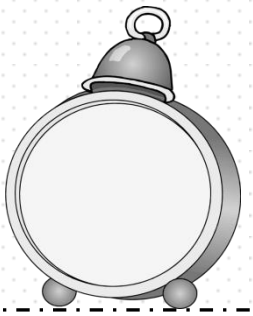

It's half past three

Copyright © 2013. englishwsheets.com. All rights reserved.